Which rows below have the same ratio of

Doll : Camera?

A	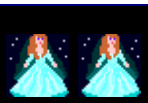	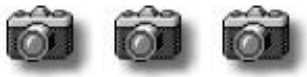
B	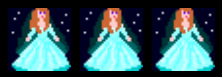	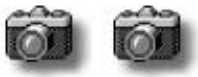
C	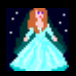	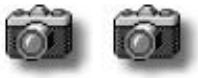
D	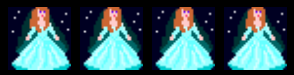	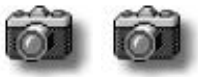
E	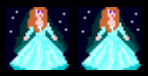	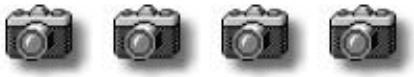

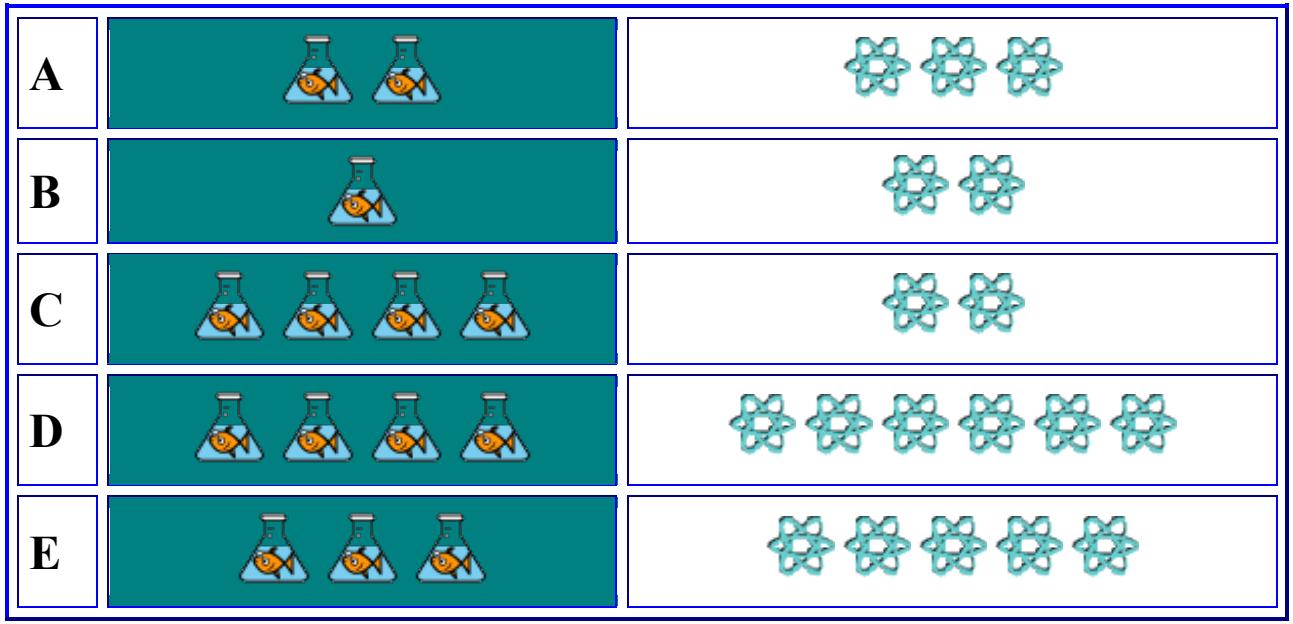

Which rows below have the same ratio of

Fish : Atom?

Which row below has a different ratio of

Spider : Lizard

from the other rows?

A	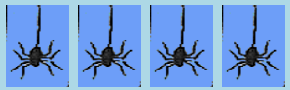	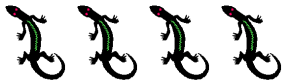
B	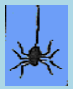	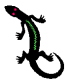
C	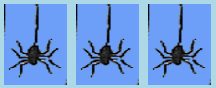	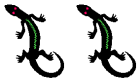
D	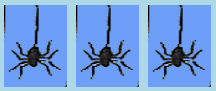	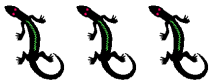
E	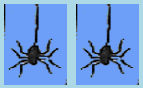	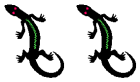

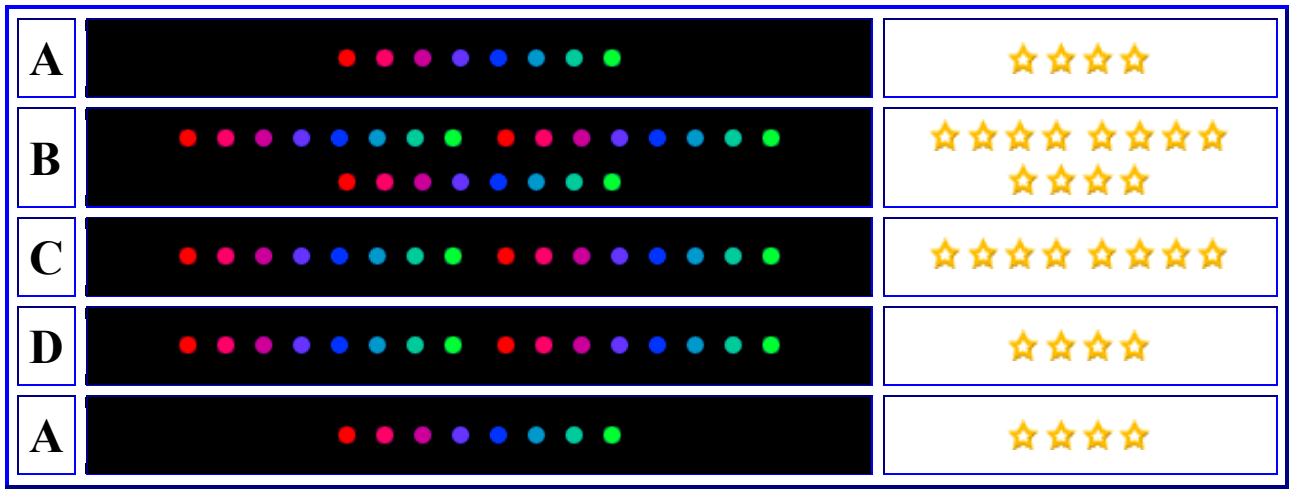

Which row below has a different ratio of

Dots : Stars

from the other rows?

Which row below has 2 dolls for every 1 camera?

A	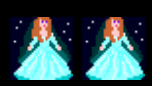	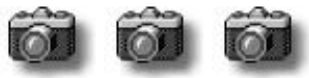
B	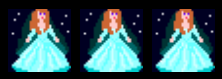	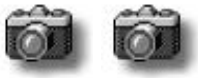
C	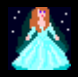	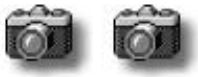
D	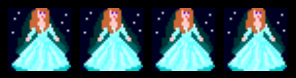	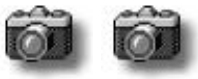
E	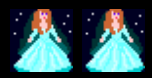	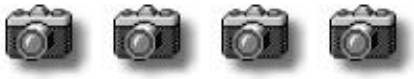

Which row below has 3 atoms for every 2 fish?

A	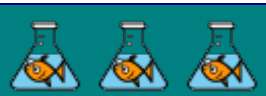	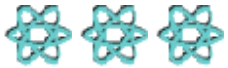
B	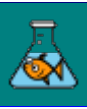	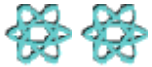
C	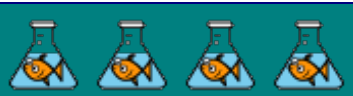	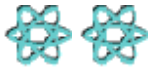
D	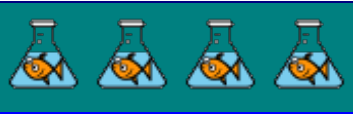	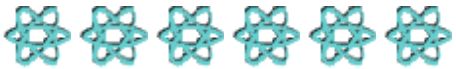
E	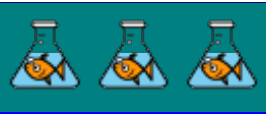	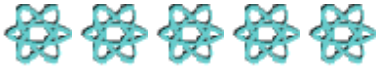

All About Ratios - Part 7

1.

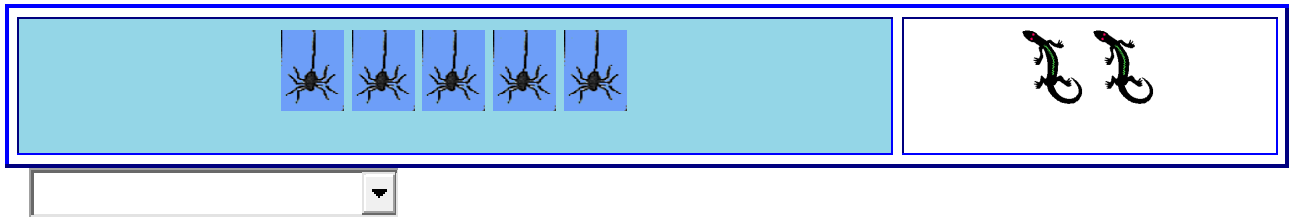

If you have spiders to lizards at the ratio below and have 12 lizards, how many spiders do you have?

2.

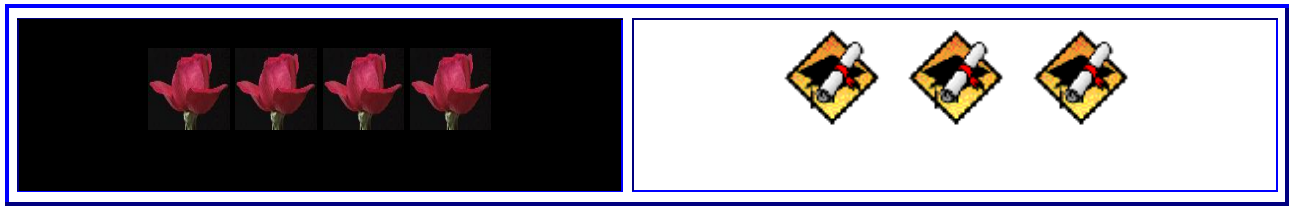

If you have roses to diplomas at the ratio below and have 24 roses, how many diplomas do you have?

3.

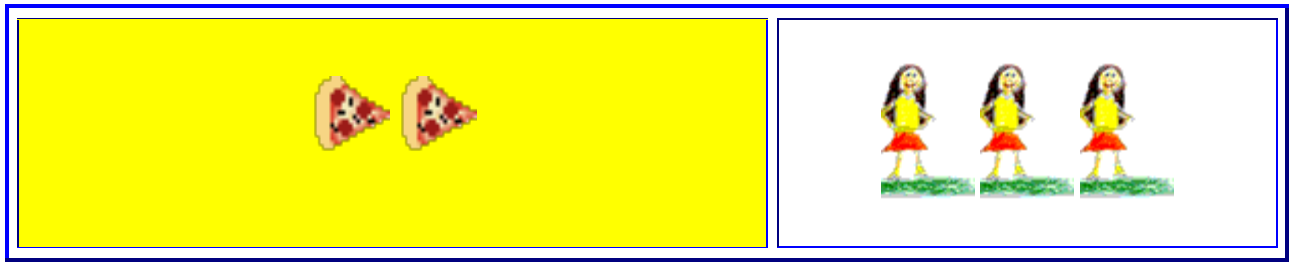

If you have pizza slices to girls at the ratio below, and if you have 33 girls, how many slices of pizza do you have?